姓名 _____

练习
**7-5**

# 找出总和

**1**

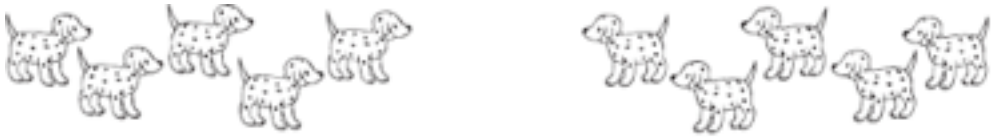

5 + 5 = 10

5 和 5 是 10.

**2**

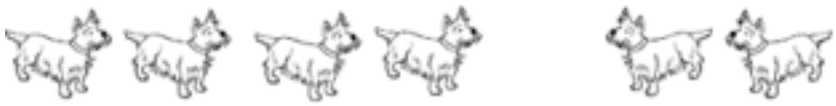

4 + 2 = 6

4 和 2 是 6.

**3**

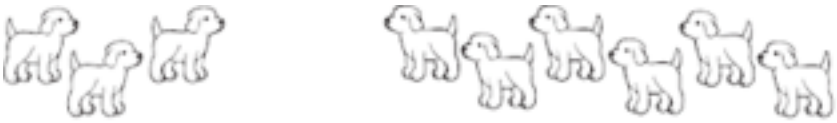

3 + 6 = 9

3 和 6 是 9.

**4**

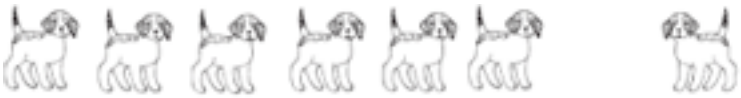

6 + 1 = 7

6 和 1 是 7.

**Directions** Have children trace the numbers to tell how many there are in each group. Have them circle the two groups to join them. Then have them trace the plus sign and equal sign and write the sum.



Copyright © Pearson Education, Inc., or its affiliates. All Rights Reserved. K