姓名 _____

复习
11-1

11 到 19 的组合

1

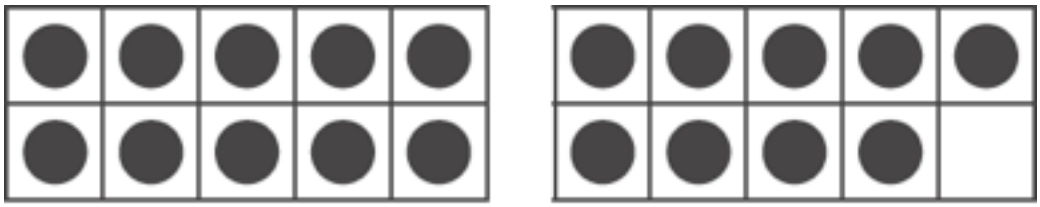

10 和 9 是 19.

2

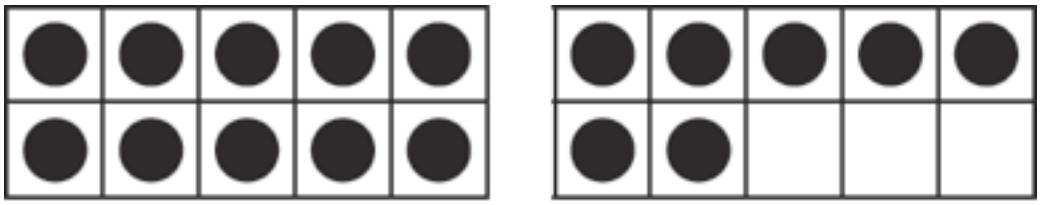

10 和 7 是 _____.

3

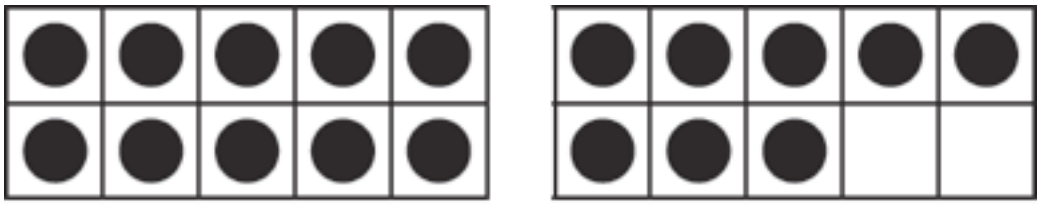

10 和 _____ 是 _____.

Directions Have children complete the number sentences to show how many counters there are in the double ten-frames.

Copyright © Pearson Education, Inc., or its affiliates. All Rights Reserved. K